Calcul

1

Combien de jetons doit apporter Picbille ?

J'ai ..... jetons.

J'ai ..... jeton.

J'ai ..... jetons.

J'ai ..... jeton.

J'ai ..... jetons.

J'ai ..... jetons.

J'ai ..... jetons.

J'ai ..... jetons.

J'ai ..... jetons.

J'ai ..... jetons.

www.lutinbazar.fr

Calcul

2

Ecris les égalités.

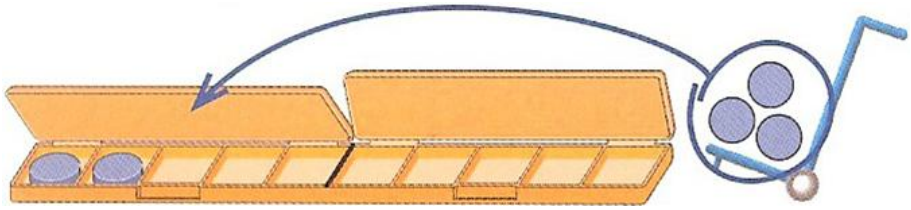

.....

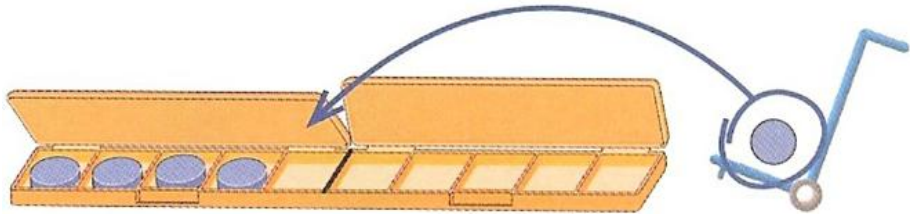

.....

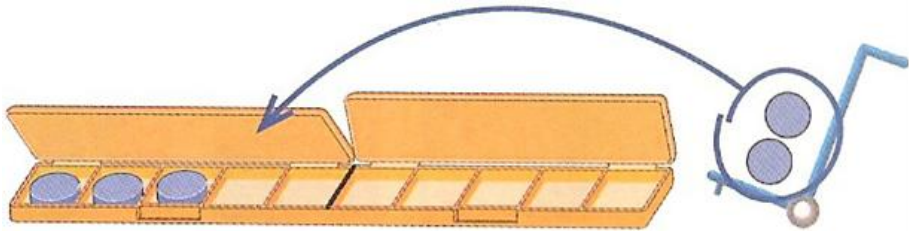

.....

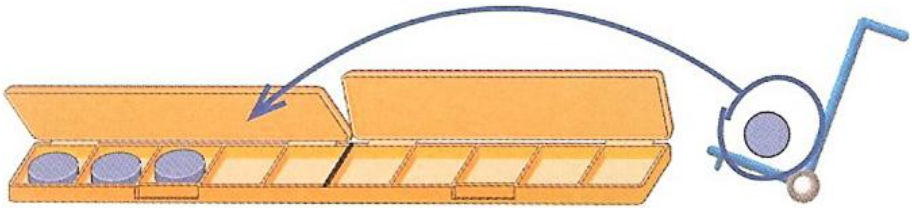

.....

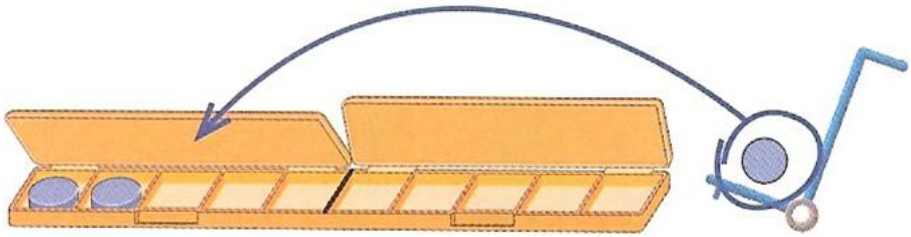

.....

www.lutinbazar.fr

Calcul

Combien de jetons doit apporter Picbille ?

J'ai 5 jetons.

J'ai 2 jetons.

J'ai 5 jetons.

J'ai 3 jetons.

J'ai 3 jetons.

J'ai 2 jetons.

J'ai 4 jetons.

J'ai 2 jetons.

J'ai 5 jetons.

J'ai 4 jetons.

www.lutinbazar.fr

Calcul

Ecris les égalités.

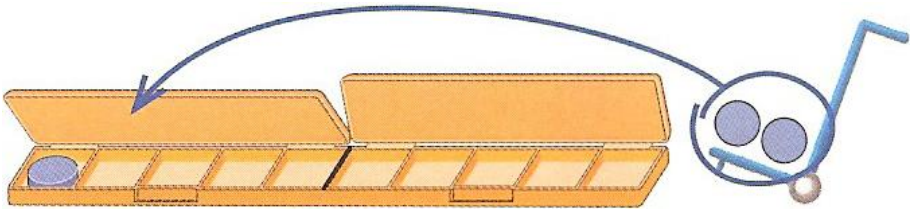

.....

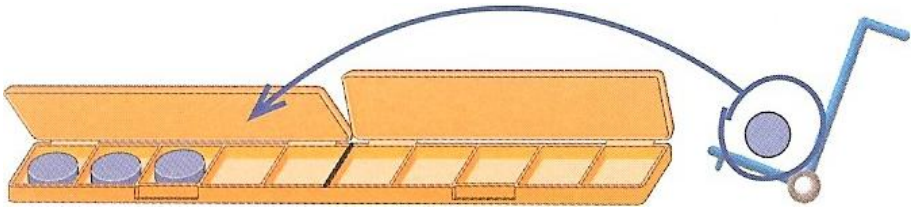

.....

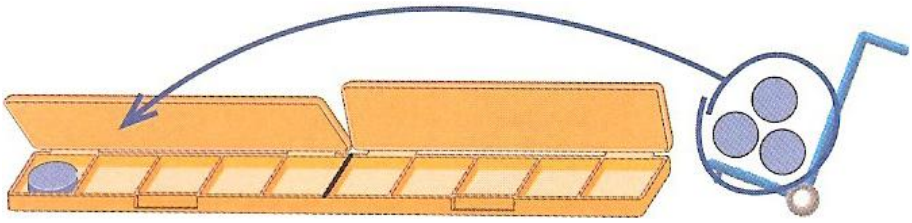

.....

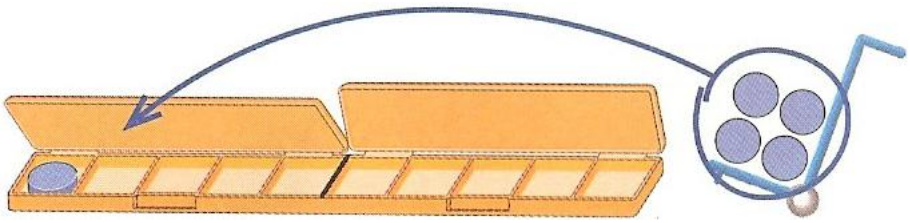

.....

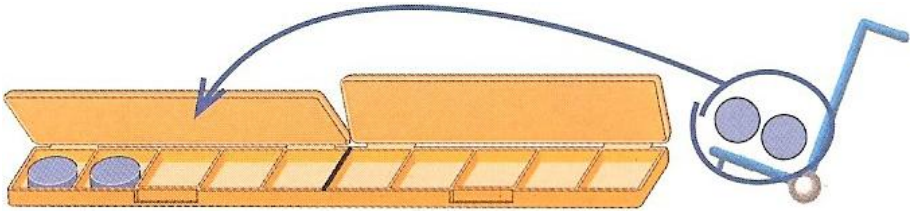

.....

www.lutinbazar.fr